Rosyth School

Mathematics

Primary 3

Revision Paper 3

/ 80

Name : _____

Class : Pr 3 - _____ Register No. : _____ Duration : 1 h 45 min

Date : _____ Parent's Signature : _____

Instructions to Pupils:

1. Do not open this booklet until you are told to do so.
2. Follow all instructions carefully.
3. This paper consists of 3 parts – Sections A, B and C.
4. For questions 1 to 15 in Section A, shade the correct ovals on the Optical Answer Sheet (OAS).
5. ANSWER ALL THE QUESTIONS.

	Maximum Marks	Marks Obtained
Section A	25	
Section B	35	
Section C	20	
Total	80	

Section A (25 marks)

Questions 1 to 5 carry 1 mark each. Questions 6 to 15 carry 2 marks each.
For questions 1 to 15, four options are given. One of them is the correct answer. Make your choice (1, 2, 3 or 4). Shade the correct oval (1, 2, 3 or 4) on the Optical Answer Sheet (OAS) provided.

1. In 8371, the digit 3 is in the _____ place.

   (1) ones

   (2) tens

   (3) hundreds

   (4) thousands

2. Find the product of 7 and 8.

   (1) 1

   (2) 15

   (3) 54

   (4) 56

3. 3 km 5 m is the same as _____ m.

   (1) 35

   (2) 305

   (3) 3005

   (4) 3500

4. 105 cents is the same as _____ .

(1) $1.05

(2) $1.50

(3) $10.50

(4) $105.00

5.

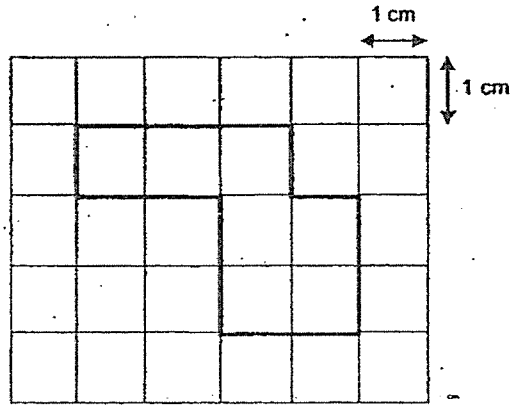

The perimeter of the figure below is _____ cm.

(1) 7

(2) 8

(3) 13

(4) 14

6. 6 tens + 9 hundreds = _____

(1) 69

(2) 690

(3) 906

(4) 960

7. 300 more than 57 tens is _____.

(1) 243

(2) 270

(3) 357

(4) 870

8. Find the difference between 3600 and 184.

(1) 3416

(2) 3426

(3) 3516

(4) 3584

9. The sum of two numbers is 5211. The smaller number is 1979. Find the greater number.

(1) 3232

(2) 3332

(3) 4768

(4) 7190

10. What is the quotient when 525 is divided by 5?

(1) 15

(2) 105

(3) 125

(4) 150

11. How many threes are there in 233?

(1) 1

(2) 2

(3) 76

(4) 77

12. Dan has 4 boxes of balloons. There are 8 balloons in each box.

He uses 12 balloons for a party. How many balloons has he left?

(1) 12

(2) 20

(3) 32

(4) 44

13. Which of the following figures is not equivalent to $\frac{1}{4}$?

(1) 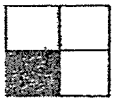

(2) 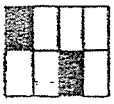

(3) 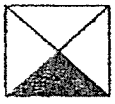

(4) 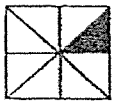

14. A pizza was cut into 6 equal pieces. Alice ate $\frac{2}{3}$ of the pizza and Carol ate $\frac{1}{6}$ of it. What fraction of the pizza was eaten?

(1) $\frac{1}{6}$

(2) $\frac{5}{6}$

(3) $\frac{3}{9}$

(4) $\frac{5}{12}$

15.

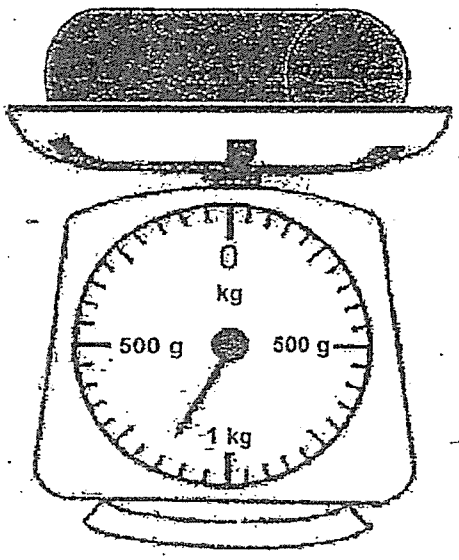

What is the mass of the object below?

(1) 1 kg 15 g

(2) 1 kg 30 g

(3) 1 kg 150 g

(4) 1 kg 300 g

Section B (35 marks)

Questions 16 to 20 carry 1 mark each. Questions 21 to 35 carry 2 marks each. Show your working clearly in the space below each question and write your answer in the answer boxes provided. Give your answers in the units stated.

Do not write in this space

16. Write four thousand and fifteen in numeral.

Answer: _____

17. What is the missing number?

7130, [?], 6730, 6530, 6330

Answer: _____

18.

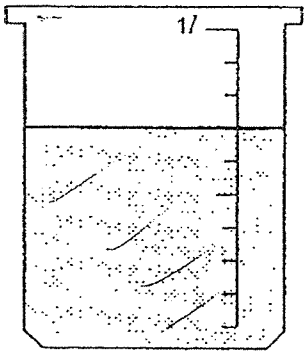

What is the volume of water in the beaker?

Answer: _____ ml

(Go on to the next page)

Do not write in this space

19. Find the sum of $25.50 and $7.

Answer: $ _____

20.

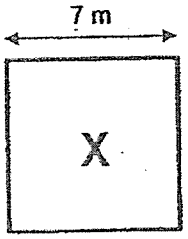

Find the area of square X.

Answer: _____ m^2

21. Find the sum of 4316 and 2784.

Answer: _____

(Go on to the next page)

22. 54 less than 67 hundreds is _____

Do not write in this space

_____

23. Find the value of (a) and (b).

Number of tricycles	1	2	5	7	8	10
Number of wheels	3	6	(a)	21	(b)	30

Answer: (a)

(b)

24. Arrange the following fractions in order. Begin with the smallest.

$$\frac{3}{5}, \frac{4}{10}, \frac{1}{2}$$

Answer: _____, _____, _____
smallest

(Go on to the next page)

25. What is the missing number in the box?

$$\frac{1}{2} = \frac{?}{6}$$

Answer: _____

Do not write in this space

26. 2 boys cut a cake into 4 pieces. Eugene ate $\frac{1}{4}$ of it. Michael ate $\frac{1}{2}$ of it.

How many pieces of the cake were left?

Answer: _____

27. 3 children shared a bar of chocolate. Edwin ate $\frac{5}{12}$ of it, Rayner ate $\frac{1}{4}$ of it and Vincent ate the rest. What fraction of the chocolate did Vincent eat? Leave your answer in the simplest form.

Answer: _____

(Go on to the next page)

28. (a) 4 m 50 cm = _____ cm

(b) 3 *l* 86 ml = _____ ml

Do not write in this space

Answer: (a) _____

(b) _____

29.

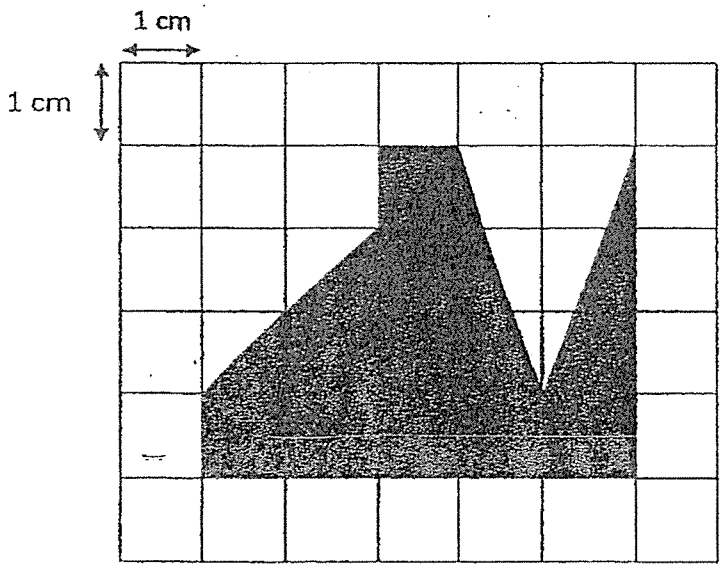

Find the area of Figure Y.

Answer: _____ cm^2

(Go on to the next page)

30.

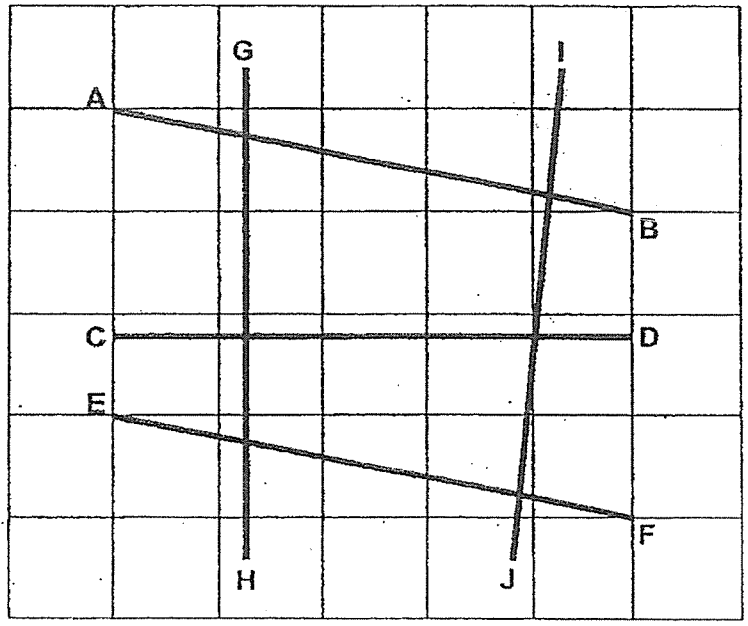

Study the figure.

(a) Name a line parallel to AB.

(b) Name a line perpendicular to CD.

Answer: (a) _____

(b) _____

31.

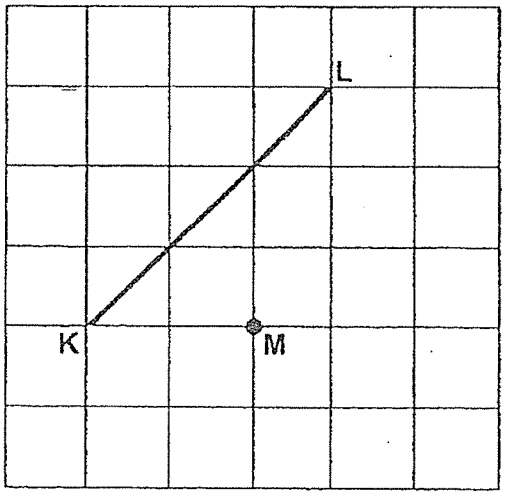

Draw a line parallel to KL that passes through point M.

Do not write in this space

(Go on to the next page)

32.

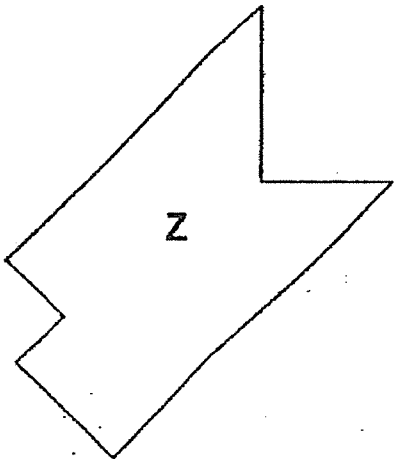

Find the number of right angles in Figure Z.

Answer: _____

Do not write in this space

33.

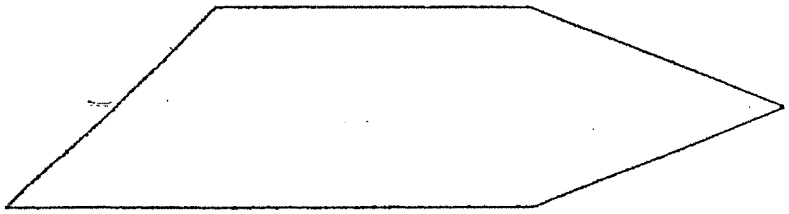

In the figure below, find the number of:

(a) acute angles

(b) obtuse angles

Answer: (a) _____

(b) _____

(Go on to the next page)

34. The table below shows the number of beads collected by four children.

Do not write in this space

Fiona	● ● ●
Gina	● ●
Haile	● ● ●
Irene	●

The children collected a total of 360 beads altogether.

How many beads does each ● stand for?

Answer: _____

35.

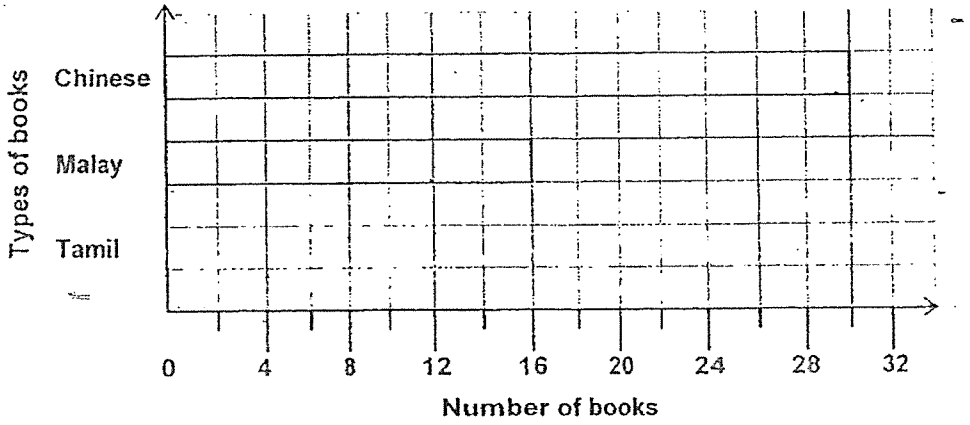

The graph below shows the number of books read by children in a class.

The number of Chinese books read by the children was the same as the total number of Malay and Tamil books read by the children.
Draw the bar for the number of Tamil books the children read.

(Go on to the next page)

Section C (20 marks)

Do not write in this space

For questions 36 to 40, show your working and statements clearly in the space below each question and write your answers in the blanks provided. The marks for each question or part question are given in the brackets. Show your units clearly.

36. At a school carnival, Nigel sold 1843 cookies.

He sold 379 cookies fewer than Pauline.

(a) How many cookies did Pauline sell?

(b) How many cookies did they sell altogether?

Answer: (a)_____[2]

(b)_____[2]

(Go on to the next page)

37. The school bookshop gives away 2 erasers for every 8 pencils bought. Mateen bought 96 pencils. How many erasers did he get?

Do not write in this space

Answer: _____ [4]

(Go on to the next page)

38.

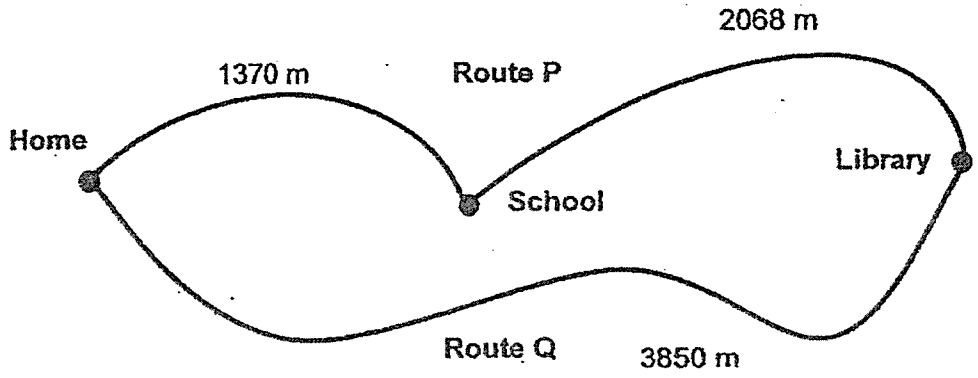

Faizah is at home. She wants to go to the library.

(a) What is the distance Faizah needs to travel if she chooses Route P?

(b) What is the difference in distance between Route P and Route Q?

Do not write in this space

Answer: (a) _____ [2]

(b) _____ [2]

(Go on to the next page)

39. Raja works at a hawker stall in a market. His earnings per day are shown in the table below. How much does he earn from Monday to Friday?

	Earning per day
Monday to thoursday	$167
Friday to Sunday	$235

Do not write in this space

Answer: _____ [4]

(Go on to the next page)

40. The length of a field is 2 times its breadth.
The perimeter of the field is 108 m.
What is the length of the field?

Do not write in this space

Answer: _____ [4]

End of Paper

ANSWER KEY

LEVEL : Primary 3
SCHOOL : Rosyth School
SUBJECT : MATHEMATICS
TERM : SA2

SA2

Q1	3	Q2	4	Q3	3	Q4	1	Q5	4
Q6	4	Q7	3	Q8	1	Q9	1	Q10	2
Q11	4	Q12	2	Q13	4	Q14	2	Q15	3

Q16	4015	Q17	6930
Q18	700 ml	Q19	$32.50
Q20	$49m^2$	Q21	7100
Q22	6646	Q23	(a) 15 (b) 24
Q24	$\frac{4}{10}, \frac{1}{2}, \frac{3}{5}$	Q25	3
Q26	1 piece of cake	Q27	$\frac{1}{3}$
Q28	(a) 450cm (b) 3086 ml	Q29	$13cm^2$
Q30	(a) EF (b) GH	Q31	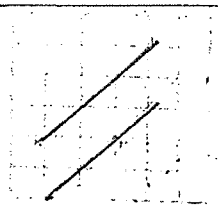
Q32	3	Q33	(a) 2 (b) 3
Q34	40	Q35	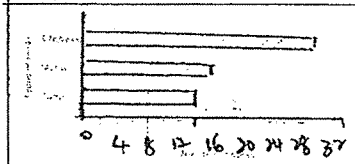
Q36	(a) 1843+379=2222 (b) 2222+1843=4065	Q37	$96 \div 8 = 12$ $12 \times 2 = 24$
Q38	(a) 1370+2068=3438m (b) 3850-3438=412m	Q39	$167 \times 4 = 668$ 668+235=903
Q40	$108 \div 6 = 18$ 18+18=36		